COMPARING CANDIES

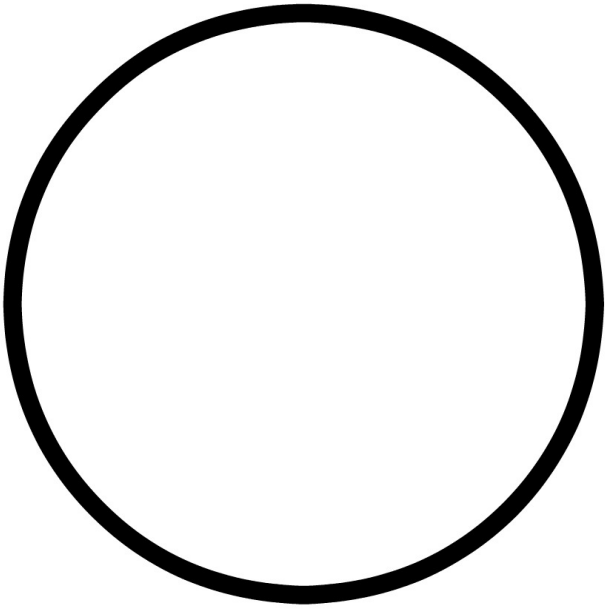

Can you guess which candy will make a longer line?

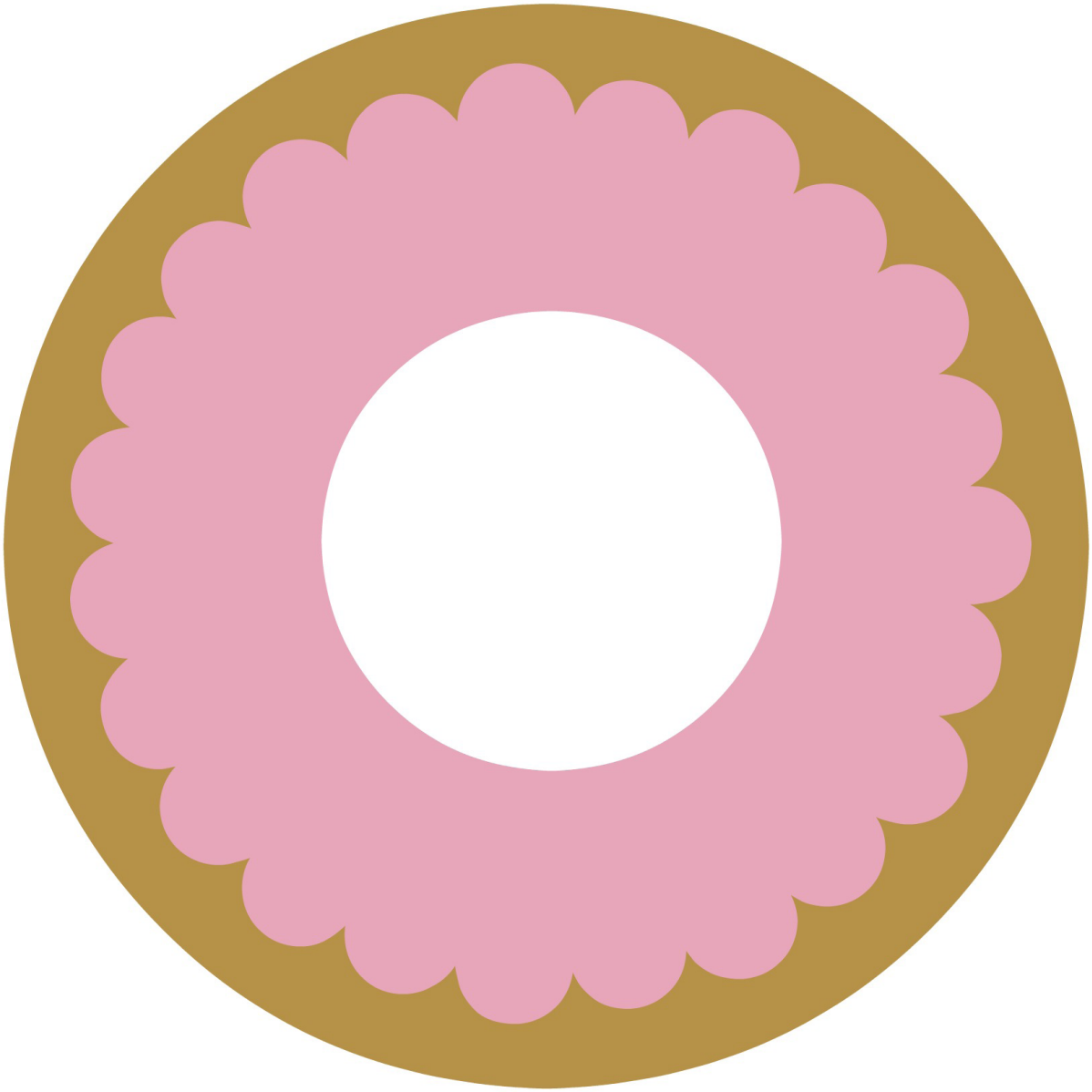

Use the counting mats below to help you figure it out.

4

5

2

4

8

4

7

5

3

6

Merry Math Worksheet

HOW MANY SPRINKLES GO ON THE DONUT? ROLL THE DICE TO SEE!

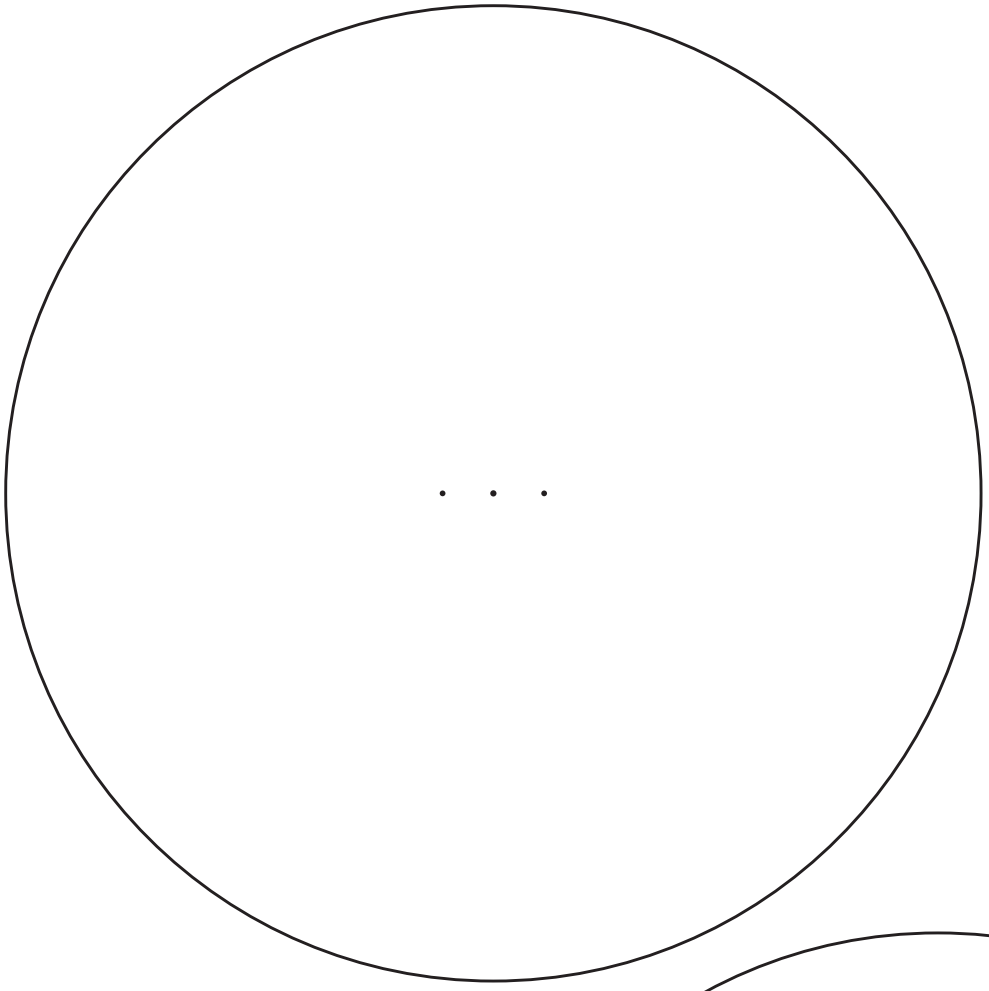

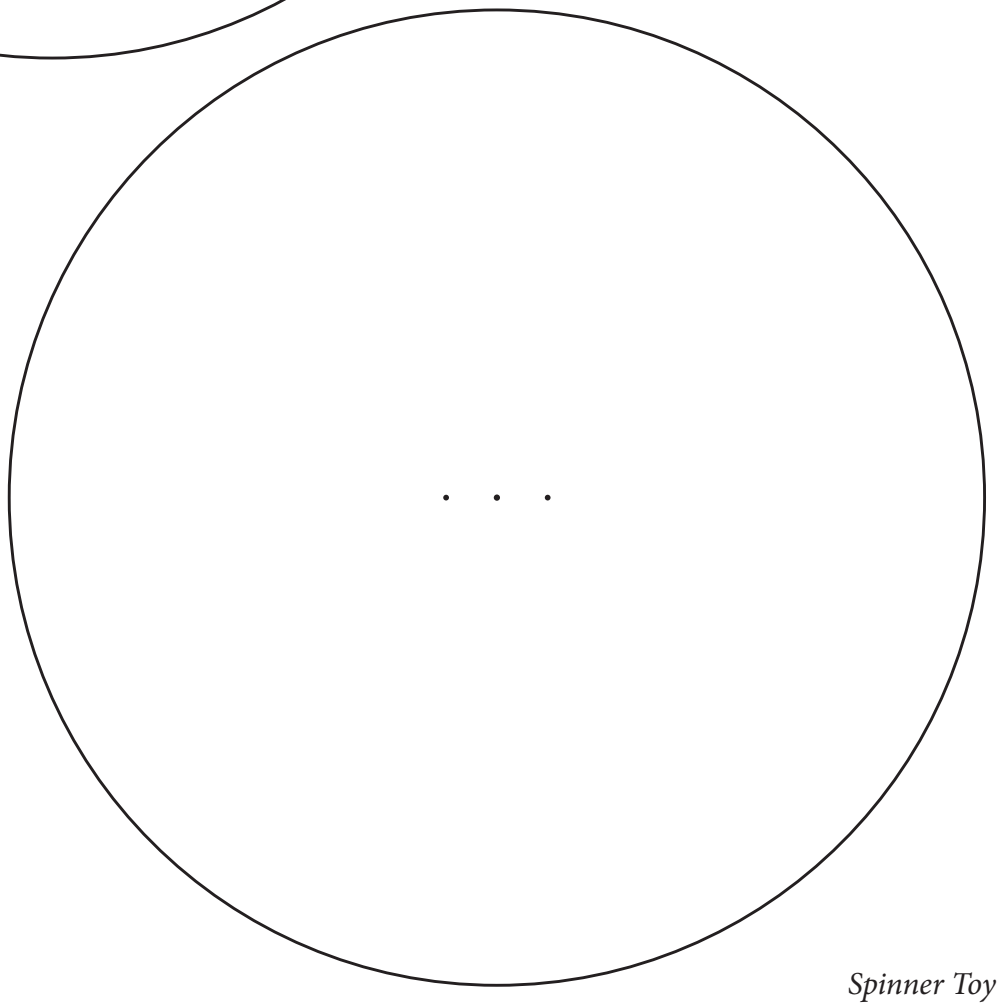

Spinner Toy